Activity

4

More or fewer? Circle the word.

There are more / fewer 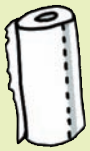 than 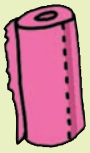 .

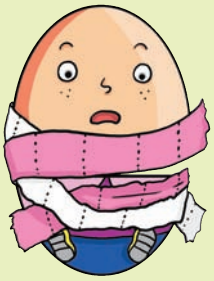

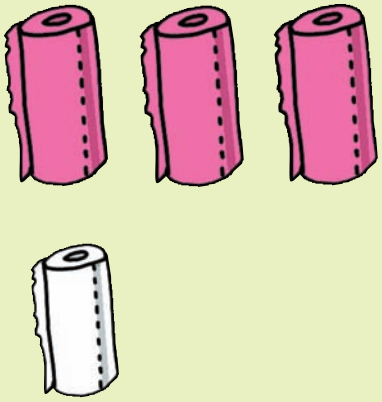

There are more / fewer 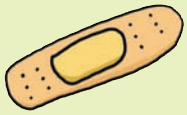 than 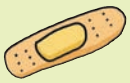 .

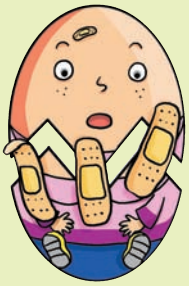

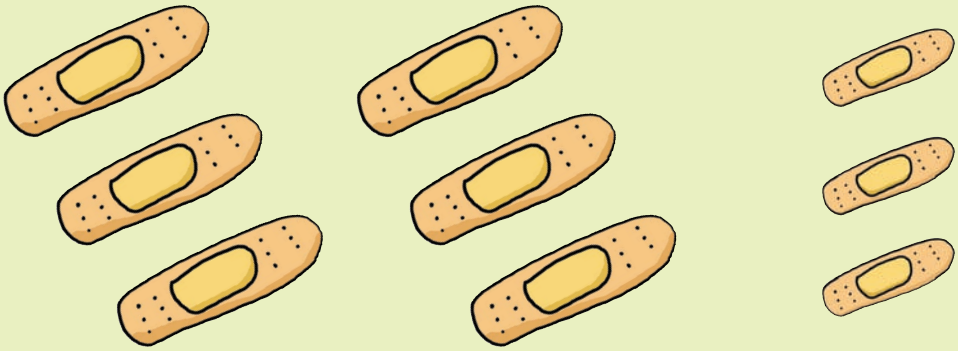