How heavy is the clock?
Write the numbers.

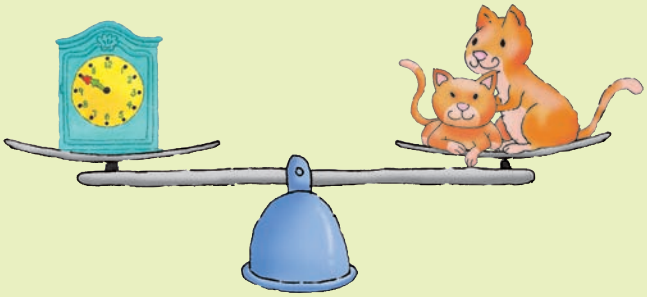

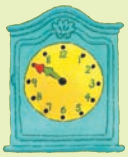

is as heavy as

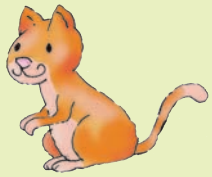

.

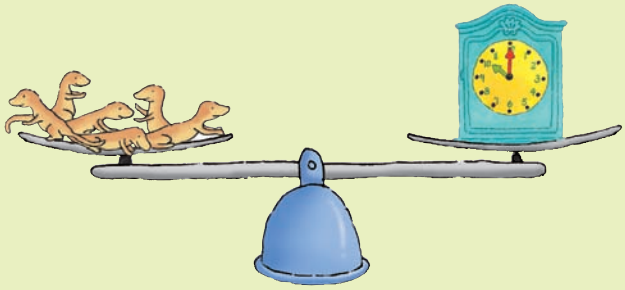

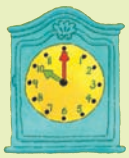

is as heavy as

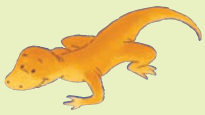

.

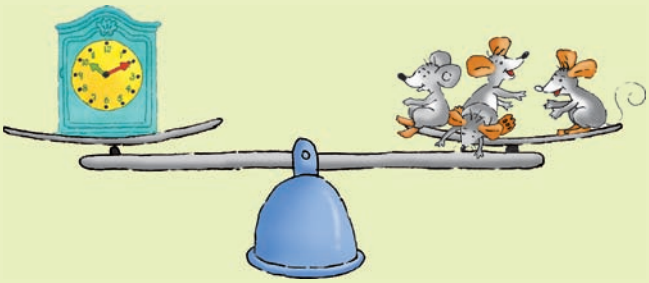

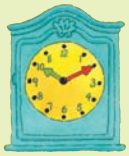

is as heavy as

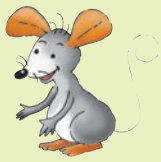

.